# CONTEO DE FIGURAS

RAZONAMIENTO MATEMATICO

▶ ***Cuenta las figuras y marca las respuestas.***

*a) 3*
*b 4*
*c) 2*
*d) 5*

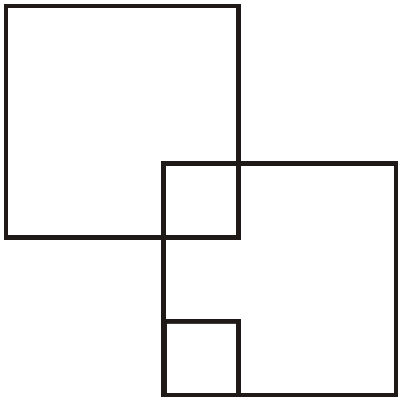

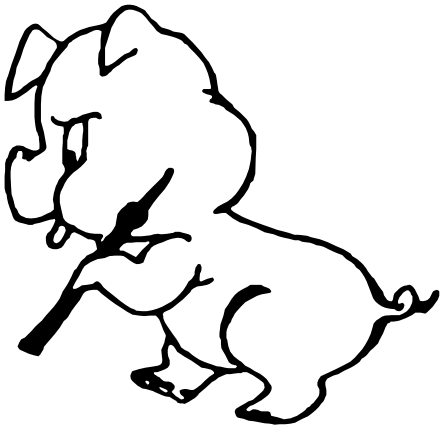

*a) 4*
*b) 2*
*c) 5*
*d) 6*

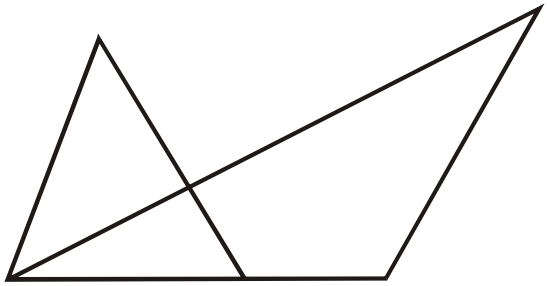

*a) 5*
*b) 6*
*c) 3*
*d) 4*

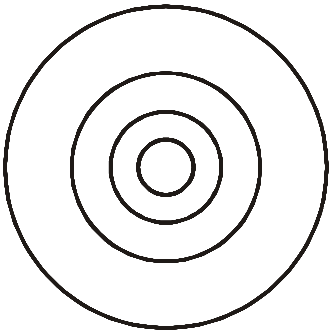

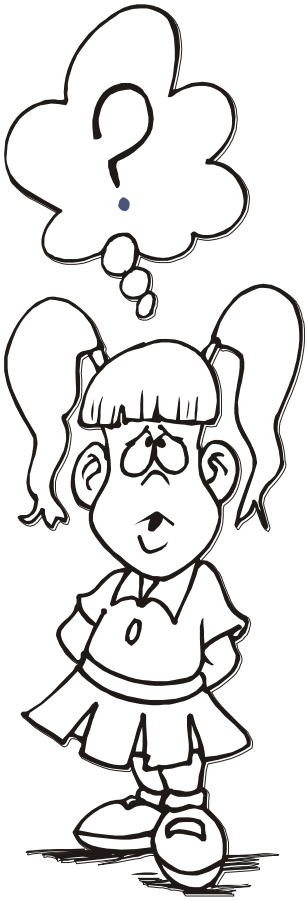

*a) 6*
*b) 3*
*c) 4*
*d) 5*

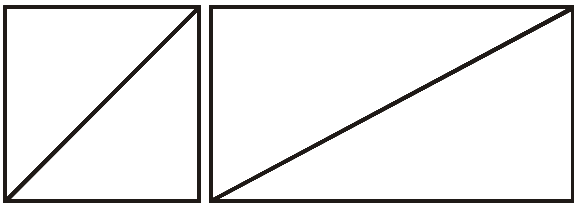

RAZONAMIENTO MATEMATICO

***JUGUEMOS CON FIGURAS***

***¿Cuántas figuras hay?***

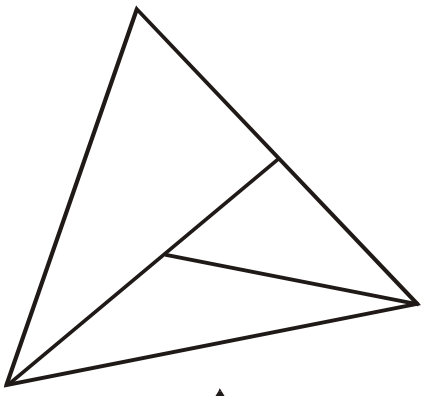

△ = _____

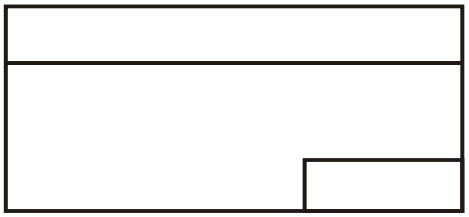

▭ = _____

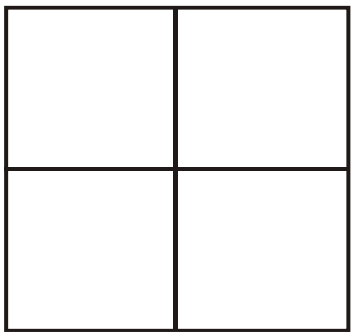

□ = _____

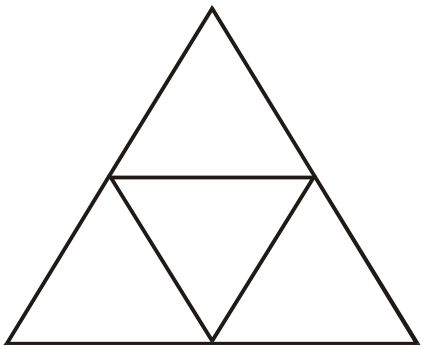

△ = _____

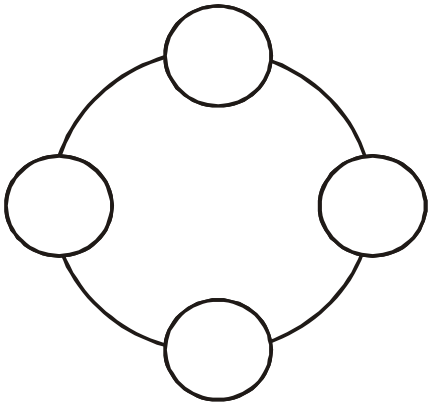

○ = _____

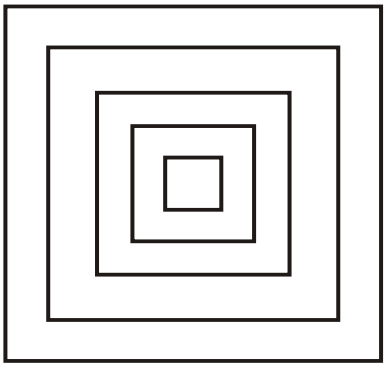

□ = _____

# Ejercicios

RAZONAMIENTO MATEMATICO

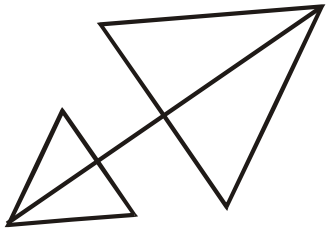

Hay _____ △

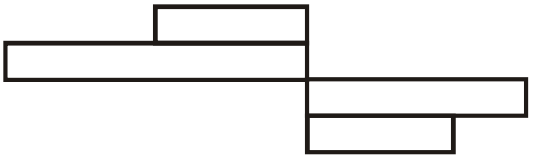

Hay _____ ▭

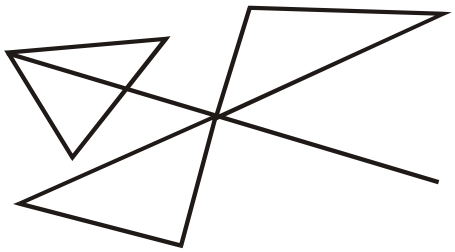

Hay _____ △

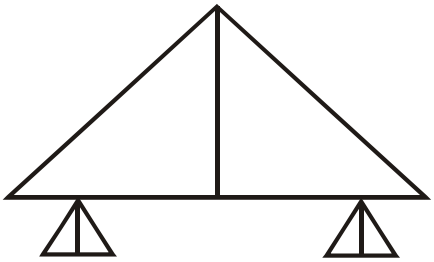

Hay _____ △

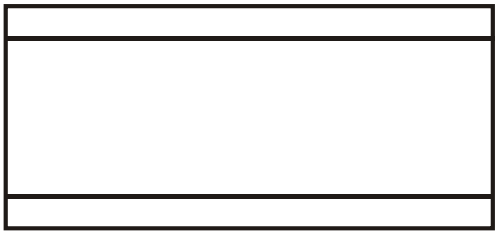

Hay _____ ▭

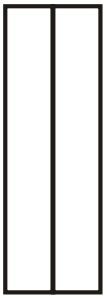

Hay _____ ▭

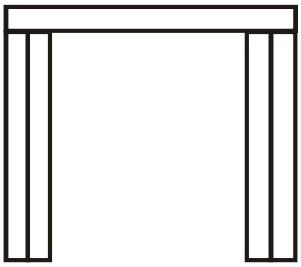

Hay _____ ▭

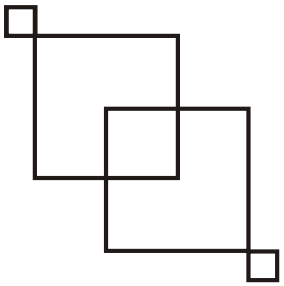

Hay _____ □

# RAZONAMIENTO MATEMATICO

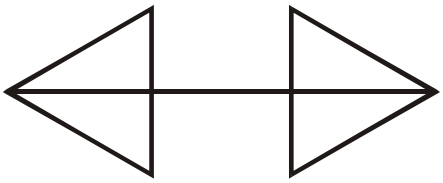

Hay _____ △

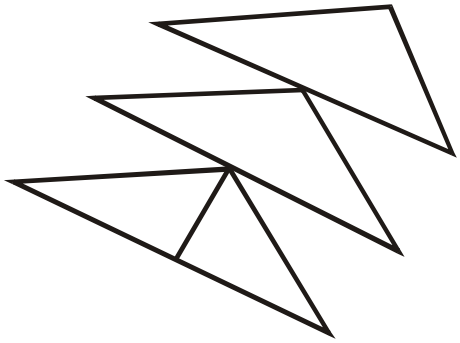

Hay _____ △

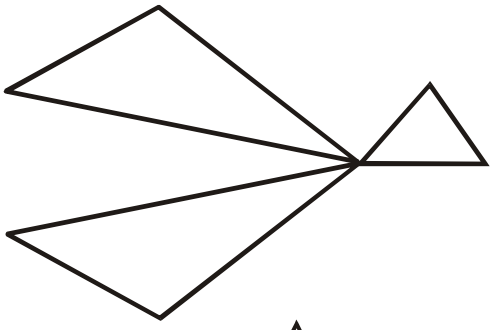

Hay _____ △

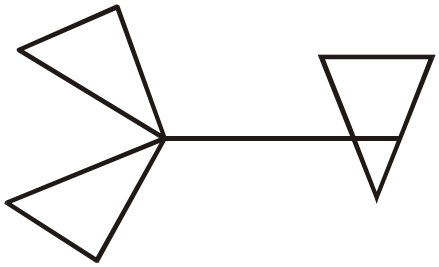

Hay _____ △

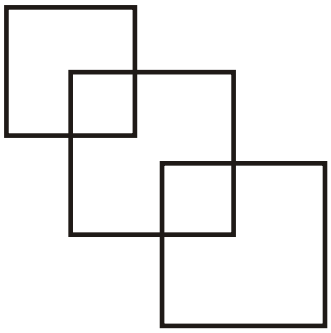

Hay _____ □

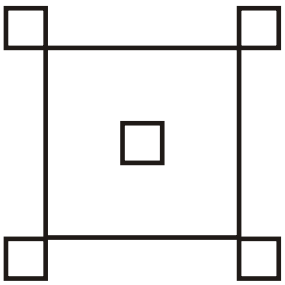

Hay _____ □

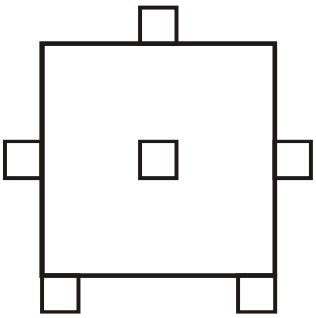

Hay _____ □

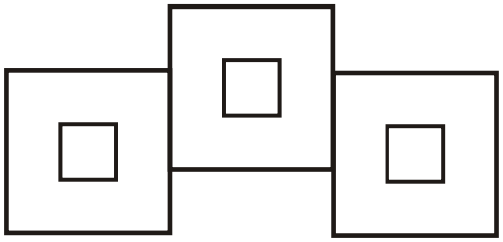

Hay _____ □